10. The table gives information about the weights, in kilograms, of 100 pigs.

Weight of pigs (w kg)	Frequency
$65 < w \leqslant 70$	4
$70 < w \leqslant 75$	10
$75 < w \leqslant 80$	34
$80 < w \leqslant 85$	32
$85 < w \leqslant 90$	16
$90 < w \leqslant 95$	4

(a) Work out the class interval which contains the median.

.....

(2)

(b) Complete the table below to show the cumulative frequency for this data.

Weight of pigs (w kg)	Cumulative frequency
$65 < w \leqslant 70$	4
$65 < w \leqslant 75$	
$65 < w \leqslant 80$	
$65 < w \leqslant 85$	
$65 < w \leqslant 90$	
$65 < w \leqslant 95$	100

(1)

(c)

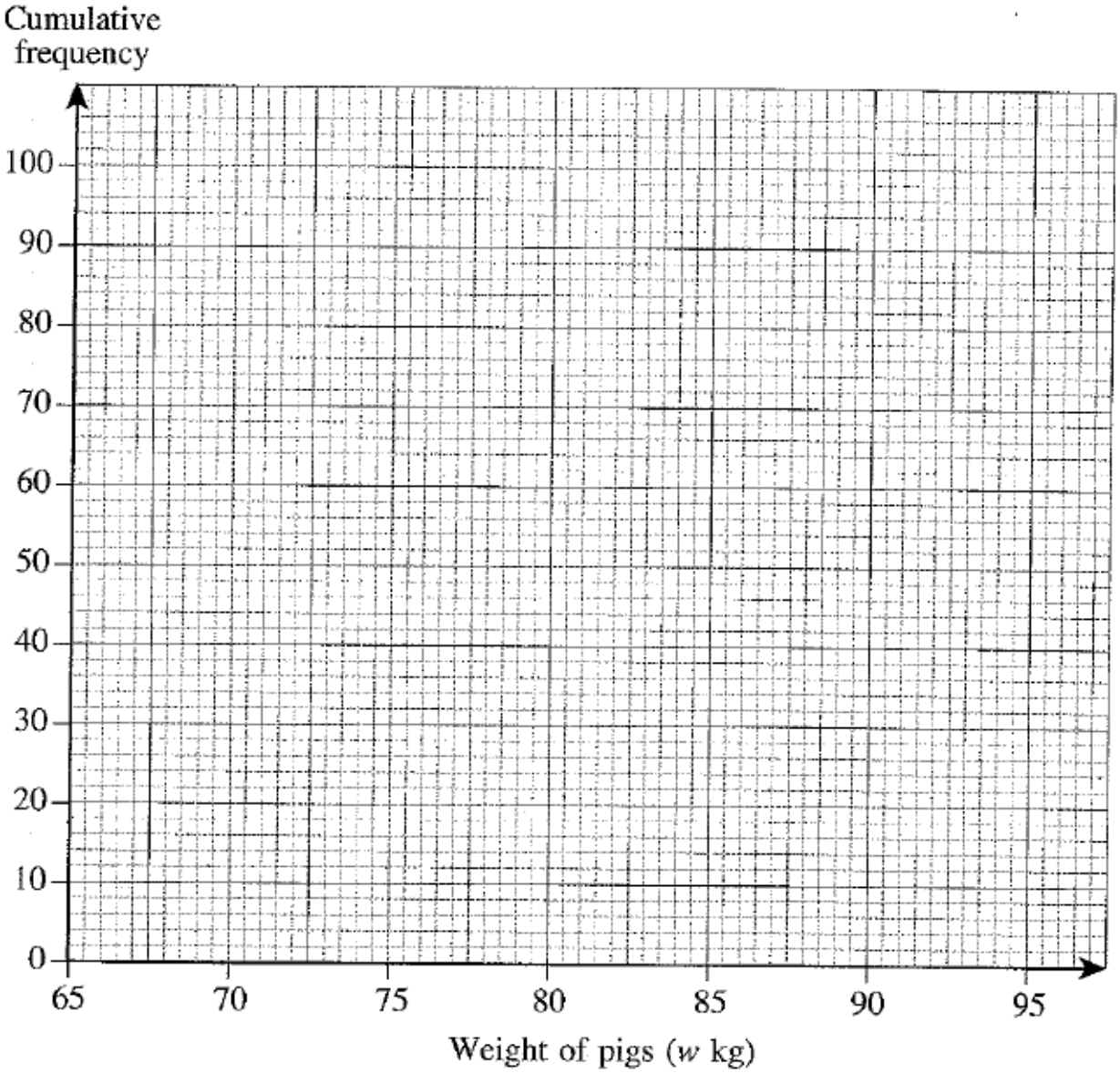

On the grid, draw a cumulative frequency graph for the data.

(3)

(d) Use your graph to work out an estimate for

(i) the interquartile range,

..... kg

(ii) the number of pigs which weigh **more** than 87.5 kg.

.....

(3)

12. 35 students with Saturday jobs took part in a survey.
They were asked the hourly rate of pay for their jobs.
This information is shown in the grouped frequency table below.

Hourly rate of pay (£x)	Frequency
$3.00 < x \leqslant 3.50$	1
$3.50 < x \leqslant 4.00$	2
$4.00 < x \leqslant 4.50$	4
$4.50 < x \leqslant 5.00$	7
$5.00 < x \leqslant 5.50$	19
$5.50 < x \leqslant 6.00$	2

(b) (i) Complete the table below to show the cumulative frequency.

Hourly rate of pay (£x)	Cumulative frequency
$3.00 < x \leqslant 3.50$	
$3.00 < x \leqslant 4.00$	
$3.00 < x \leqslant 4.50$	
$3.00 < x \leqslant 5.00$	
$3.00 < x \leqslant 5.50$	
$3.00 < x \leqslant 6.00$	

(ii) Draw the cumulative frequency graph for this data on the grid opposite.

(4)

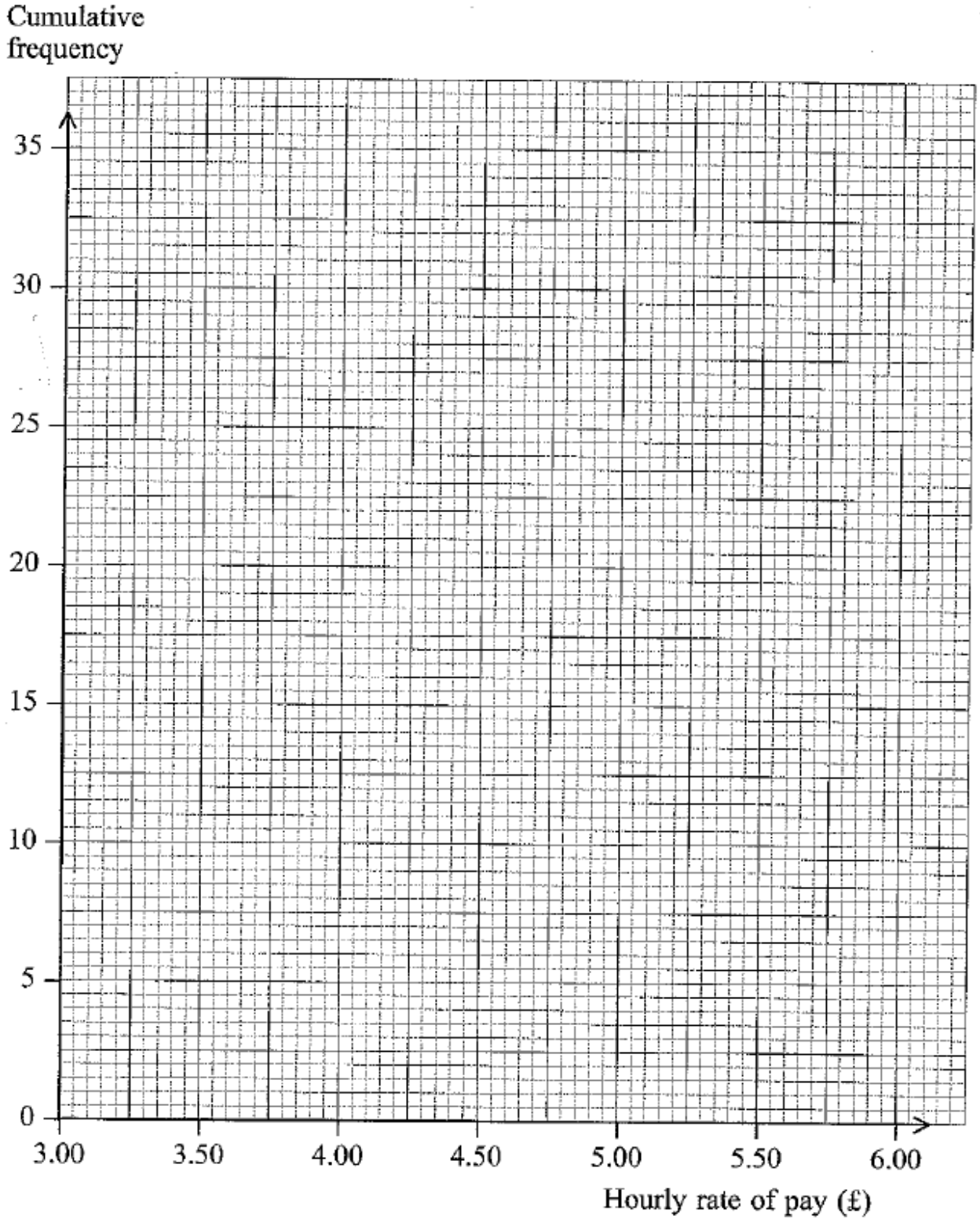

(c) Use your graph to work out an estimate for the interquartile range.

£ .....

(2)

10. At a supermarket, members of staff recorded the lengths of time that 80 customers ha to wait in the queues at the check-outs.

The waiting times are grouped in the frequency table below.

Waiting time (t seconds)	Frequency
$0 < t \leqslant 50$	4
$50 < t \leqslant 100$	7
$100 < t \leqslant 150$	10
$150 < t \leqslant 200$	16
$200 < t \leqslant 250$	30
$250 < t \leqslant 300$	13

(a) Complete the cumulative frequency table below.

Waiting time (t seconds)	Cumulative frequency
$0 < t \leqslant 50$	
$0 < t \leqslant 100$	
$0 < t \leqslant 150$	
$0 < t \leqslant 200$	
$0 < t \leqslant 250$	
$0 < t \leqslant 300$	

(2)

(b) On the grid opposite, draw a cumulative frequency graph for this data.

(2)

(c) Use your graph to work out an estimate for

(i) the median waiting time,

..... seconds

(ii) the number of these customers who had to wait for more than 3 minutes.

.....

(3)

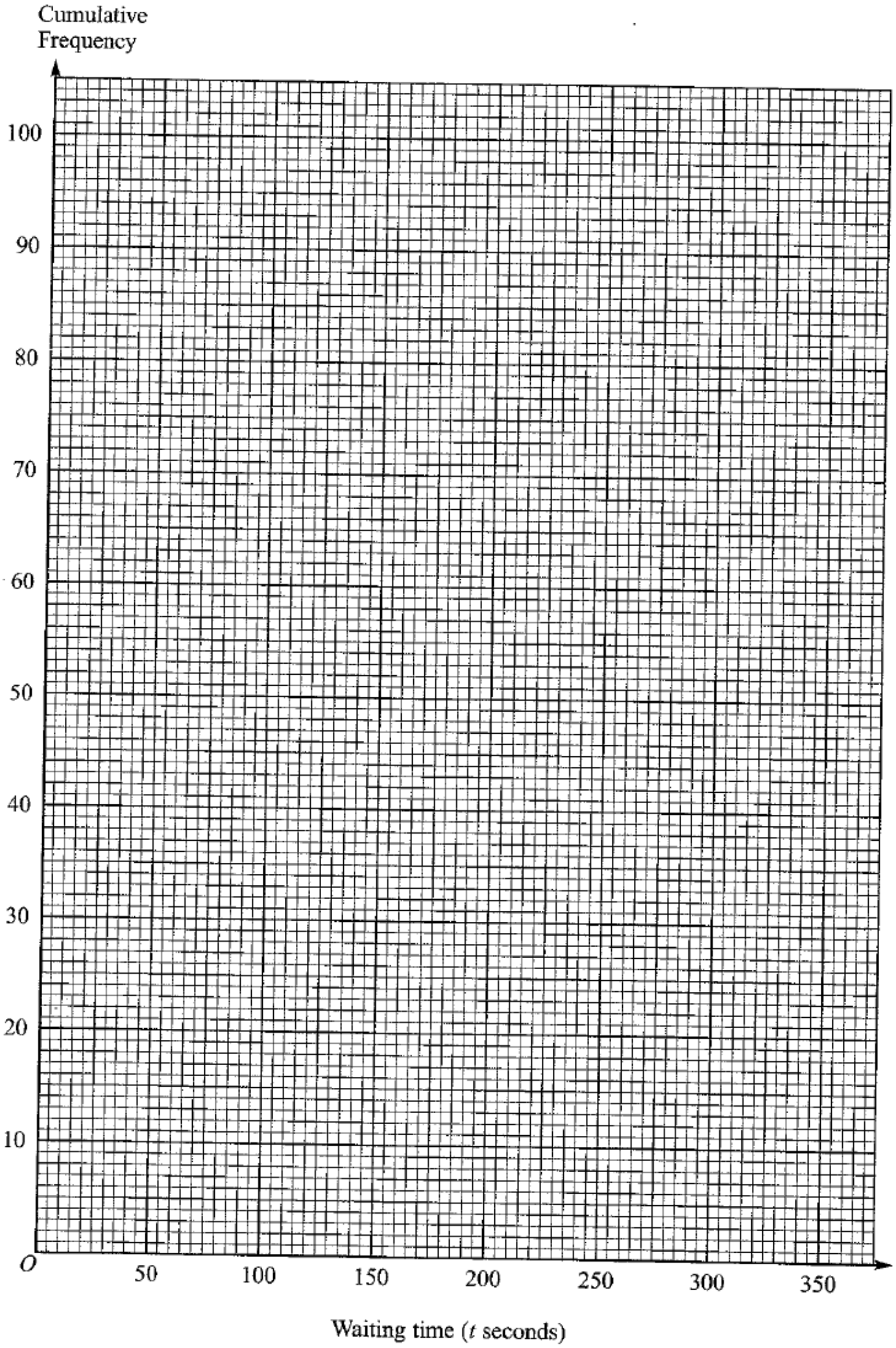
Cumulative Frequency
100
90
80
70
60
50
40
30
20
10
O
50
100
150
200
250
300
350
Waiting time (t seconds)